9	-9
$\frac{9}{16}$	$-\frac{9}{16}$
19	-19
n^2	$-n^2$
n^x	$-n^x$